Name : _____ Score : _____

Ordered Pairs

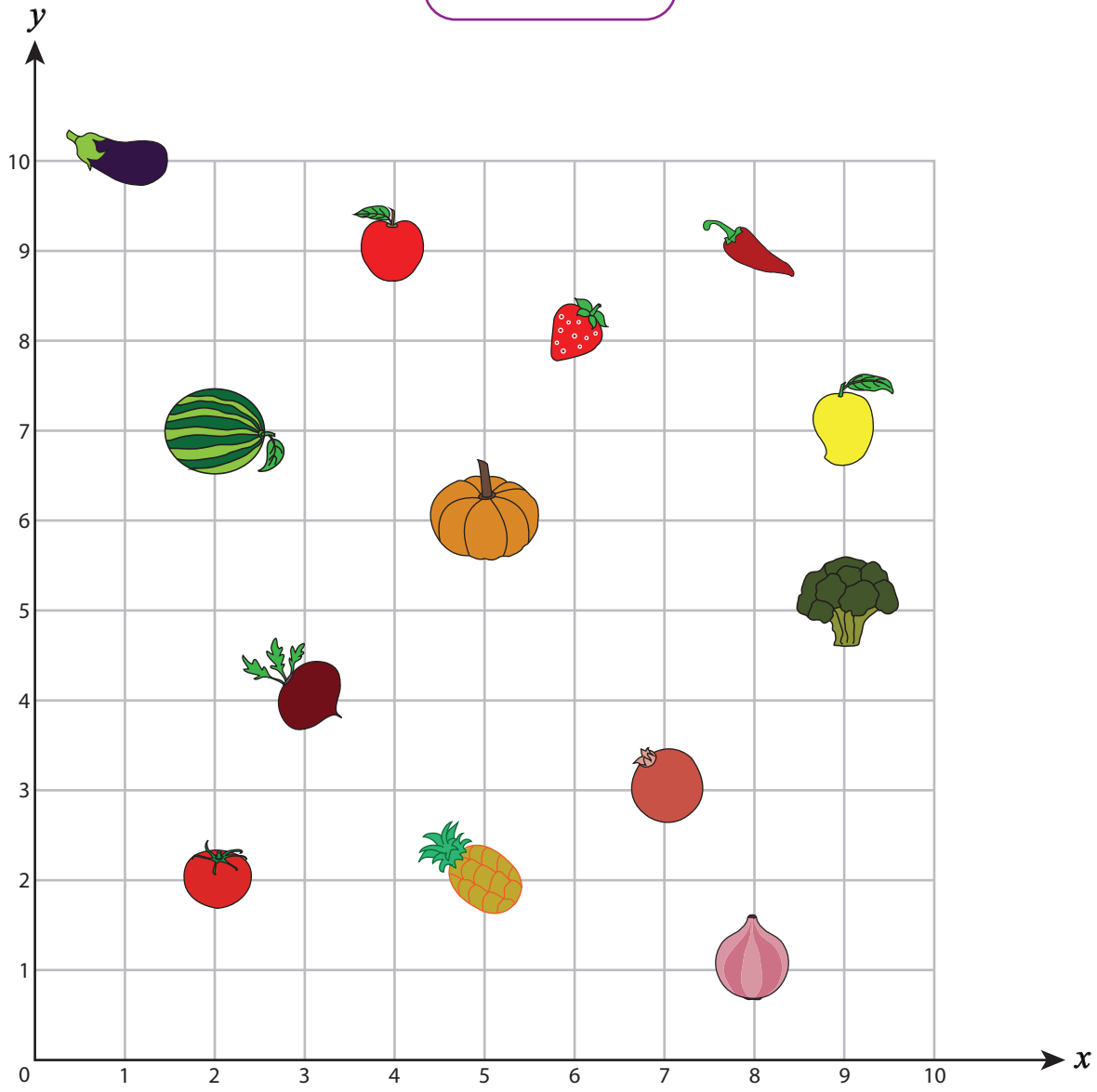

A) Write the ordered pair for each item.

1) 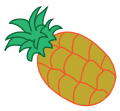 _____

2) 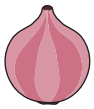 _____

3) 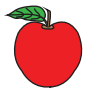 _____

4) 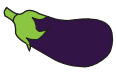 _____

5) 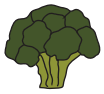 _____

B) Write the item located at each ordered pair.

6) (2, 2) _____

7) (9, 7) _____

8) (2, 7) _____

9) (3, 4) _____

10) (7, 3) _____

Name : _____ Score : _____

Answer Key

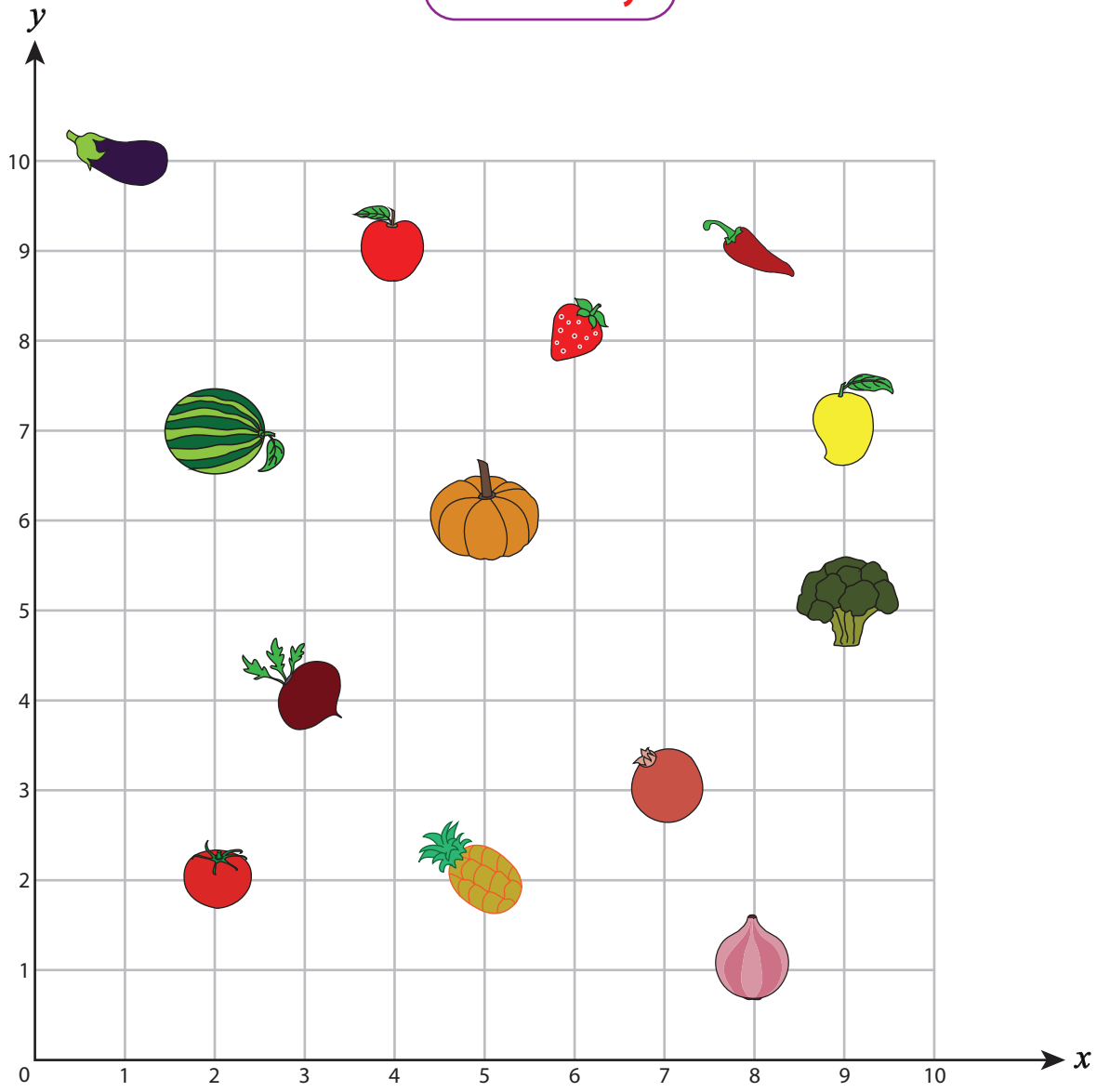

A) Write the ordered pair for each item.

1) 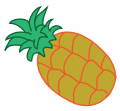 (5, 2)

2) 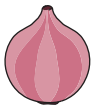 (8, 1)

3) 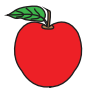 (4, 9)

4) 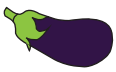 (1, 10)

5) 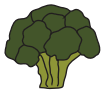 (9, 5)

B) Write the item located at each ordered pair.

6) (2, 2) Tomato

7) (9, 7) Mango

8) (2, 7) Watermelon

9) (3, 4) Beet root

10) (7, 3) Pomegranate