Name : _____ Score : _____

Ordered Pairs

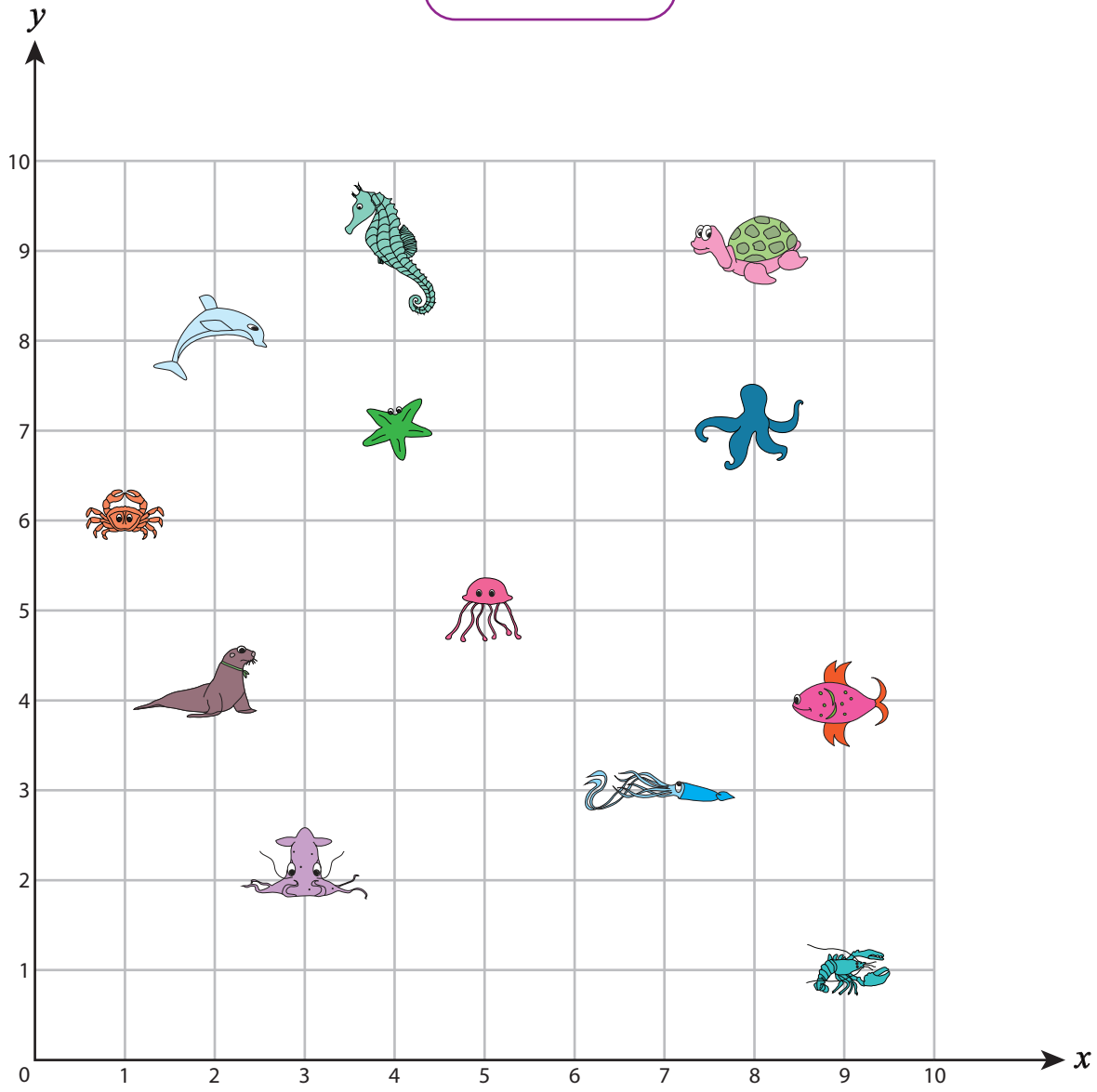

A) Write the ordered pair for each sea creature.

1) 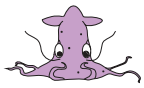 _____

2) 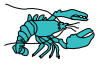 _____

3) 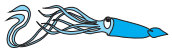 _____

4) 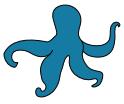 _____

5) 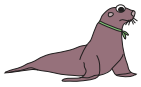 _____

B) Write the sea creature located at each ordered pair.

6) (5, 5) _____

7) (1, 6) _____

8) (4, 7) _____

9) (8, 9) _____

10) (9, 4) _____

Name : _____ Score : _____

Answer Key

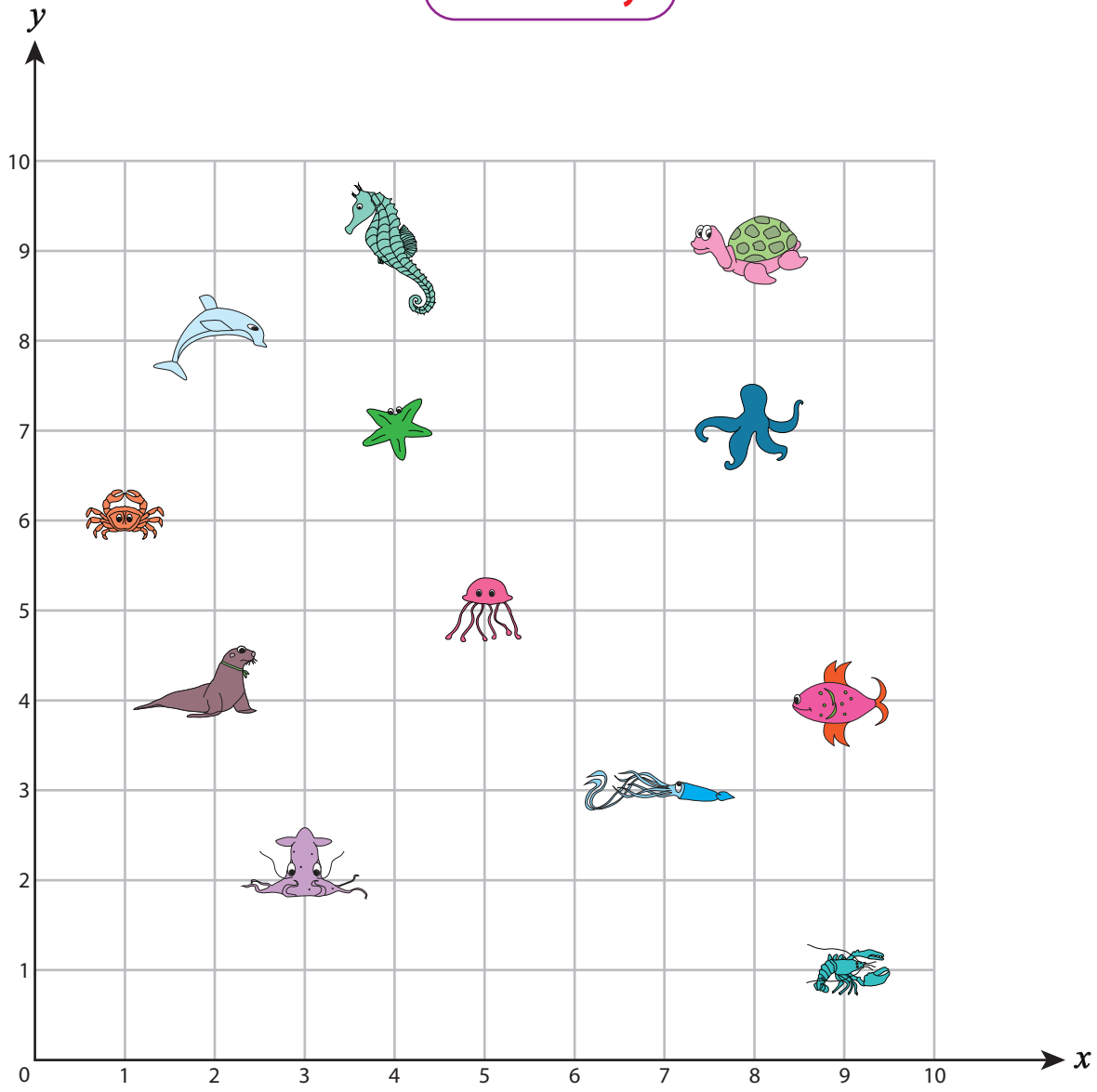

A) Write the ordered pair for each sea creature.

1) 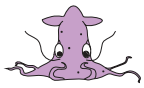 (3, 2)

2) 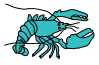 (9, 1)

3) 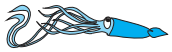 (7, 3)

4) 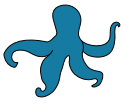 (8, 7)

5) 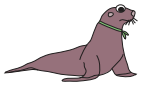 (2, 4)

B) Write the sea creature located at each ordered pair.

6) (5, 5) Jelly fish

7) (1, 6) Crab

8) (4, 7) Star fish

9) (8, 9) Turtle

10) (9, 4) Fish